Name _____ Date _____

1. Label the shaded part of each picture as one half of the shape or one quarter of the shape.

A 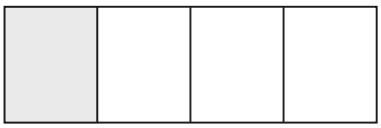

B 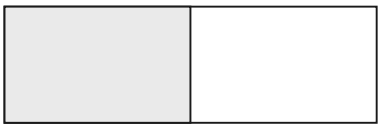

Which picture has been cut into more equal parts? ____

Which picture has larger equal parts? ___

Which picture has smaller equal parts? ___

2. Write whether the shaded part of each shape is a half or a quarter.

a. 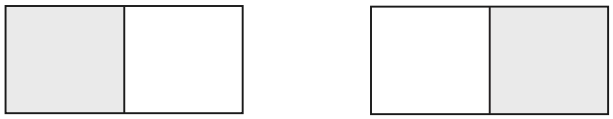

_____ _____

b. 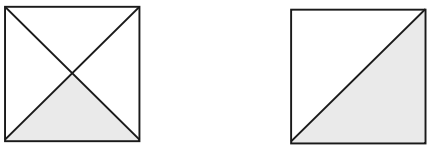

_____ _____

c. 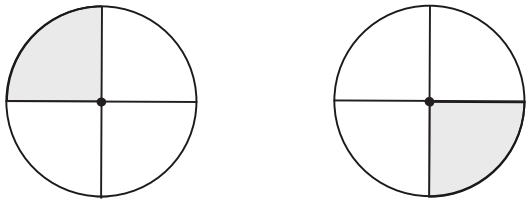

_____ _____

d. 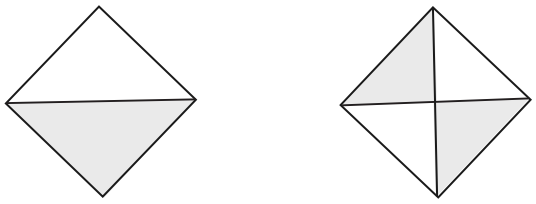

_____ _____

©2015 Great Minds. eureka-math.org
G1-M5-SE-1.3.0-08.2015

3. Color part of the shape to match its label. Circle the phrase that would make the statement true.

a.

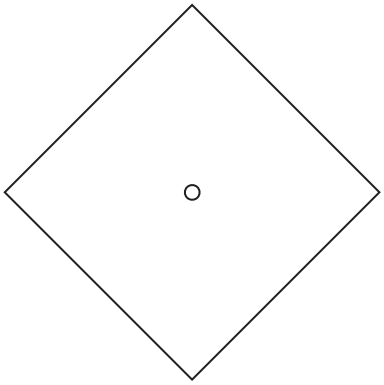

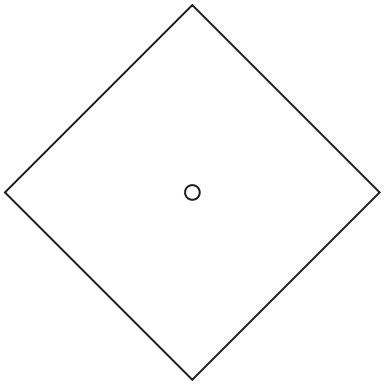

One quarter of the square

is larger than

is smaller than

is the same size as

one half of the square.

b.

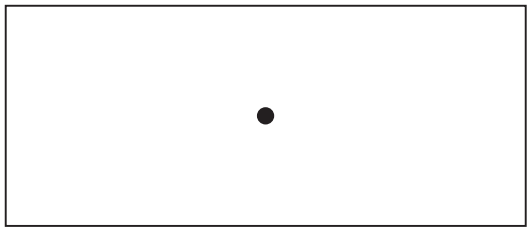

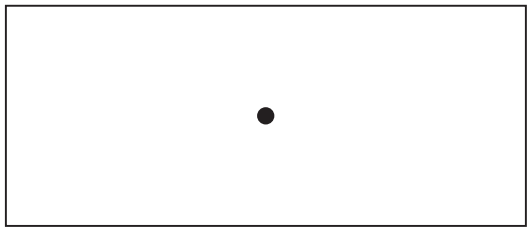

One quarter of the rectangle

is larger than

is smaller than

is the same size as

one fourth of the rectangle.

©2015 Great Minds. eureka-math.org
G1-M5-SE-1.3.0-08.2015