Name _____ Date _____

Circle the correct clock.

1. Half past 2 o'clock

a.

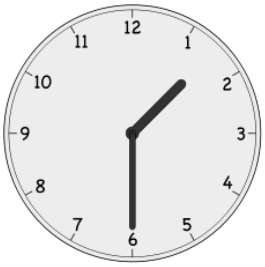

b.

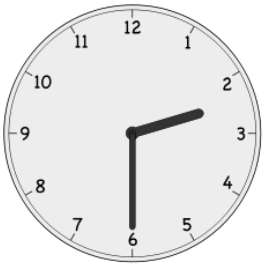

c.

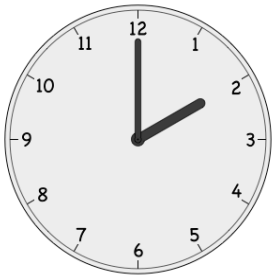

2. Half past 10 o'clock

a.

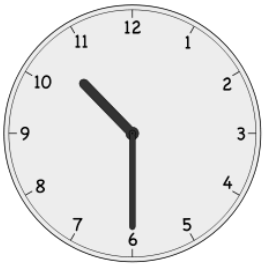

b.

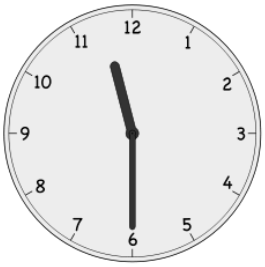

c.

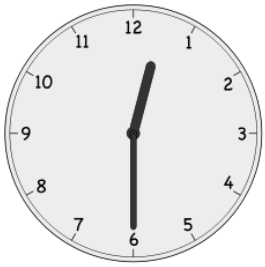

3. 6 o'clock

a.

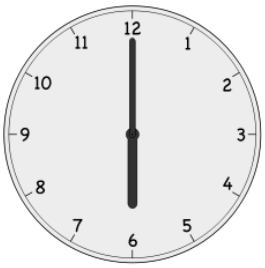

b.

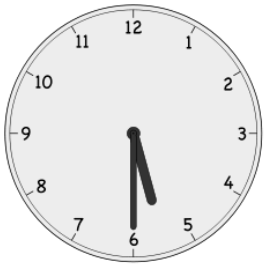

c.

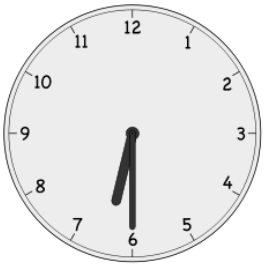

4. Half past 8 o'clock

a.

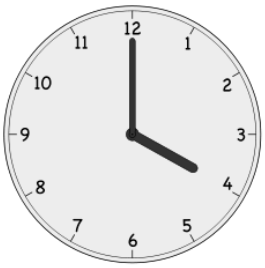

b.

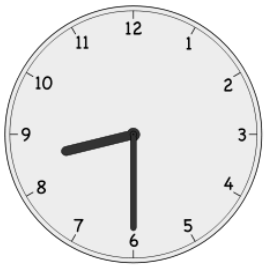

c.

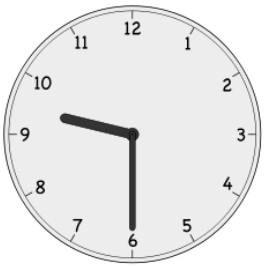



©2015 Great Minds. eureka-math.org
G1-M5-SE-1.3.0-08.2015

Write the time shown on each clock to tell about Lee's day.

| | |
|---|---|
| 5. 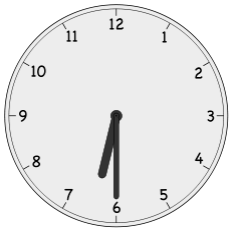 Lee wakes up at _____. | 6. 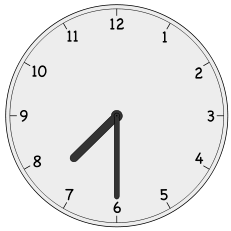 He takes the bus to school at _____. |
| 7. 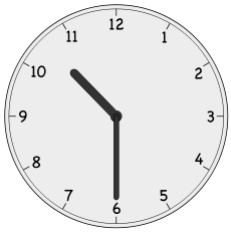 He has math at _____. | 8. 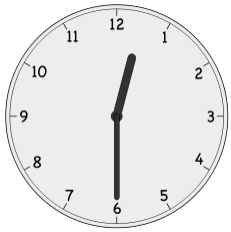 He eats lunch at _____. |
| 9. 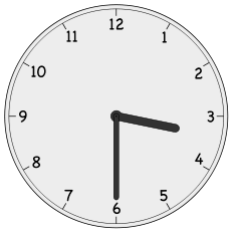 He has basketball practice at _____. | 10. 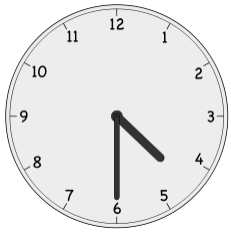 He does his homework at _____. |
| 11. 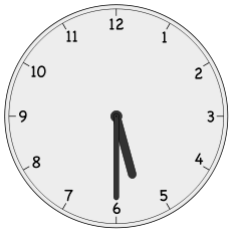 He eats dinner at _____. | 12. 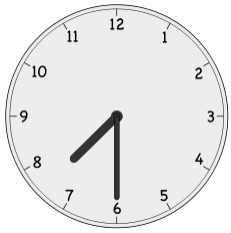 He goes to bed at _____. |



©2015 Great Minds. eureka-math.org
G1-M5-SE-1.3.0-08.2015