Name _____ Date _____

1. Match each clock to the time it shows.

a. 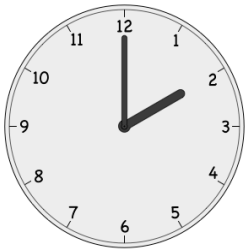

b. 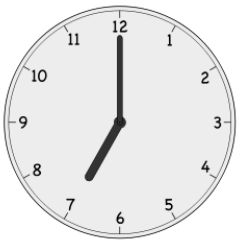

c. 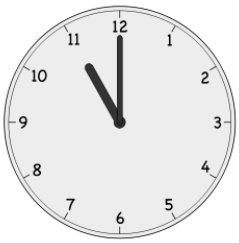

d. 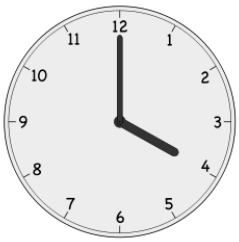

e. 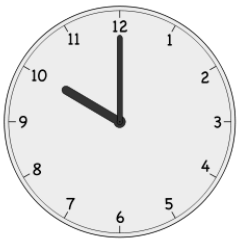

f. 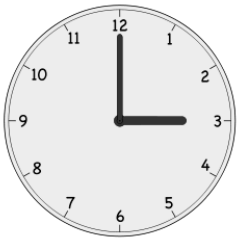

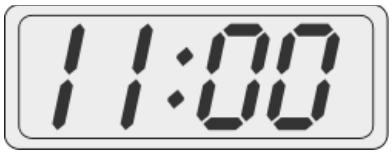

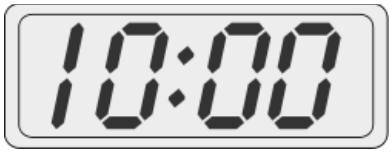

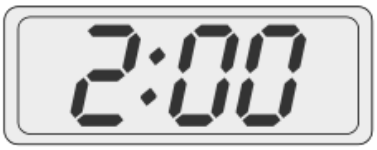

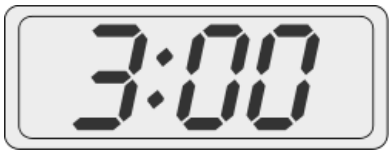

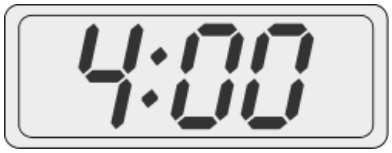

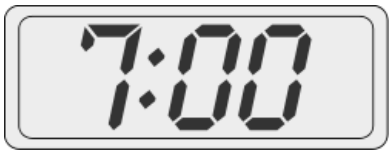

4 o'clock

7 o'clock

11 o'clock

10 o'clock

3 o'clock

2 o'clock

©2015 Great Minds. eureka-math.org
G1-M5-SE-1.3.0-08.2015

2. Put the hour hand on the clock so that the clock matches the time. Then, write the time on the line.

a. 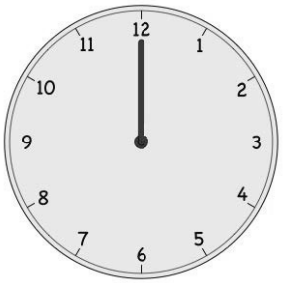

6 o'clock

6:00

b. 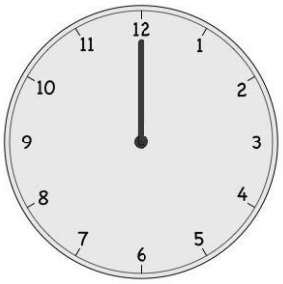

9 o'clock

_____

c. 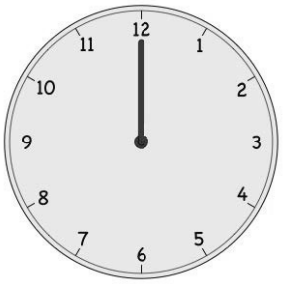

12 o'clock

_____

d. 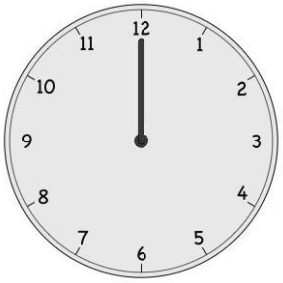

7 o'clock

_____

e. 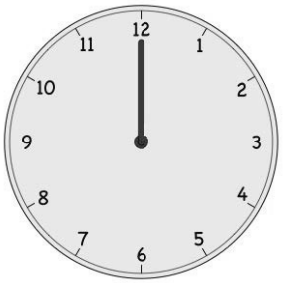

1 o'clock

_____

©2015 Great Minds. eureka-math.org
G1-M5-SE-1.3.0-08.2015